Year 5

Maths: Tuesday 19/10/21

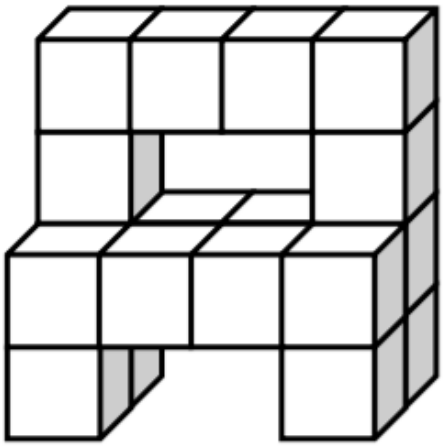

1. Draw this structure from:
   Top

   Front

   Side

2.

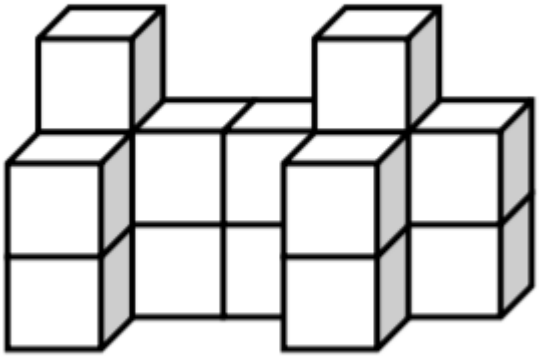

How many cubic units makes up this structure? Explain your answer.

3. Draw this structure from:
   Top

   Front

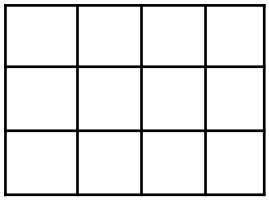

Side

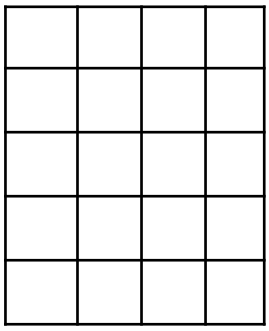

4. How many cubic units makes up this structure? Explain your answer.

5. If each side of the cube is 1 cm long, construct a rectangular prism which is 4 cm long, 3 cm wide and 1 cm high.

Top

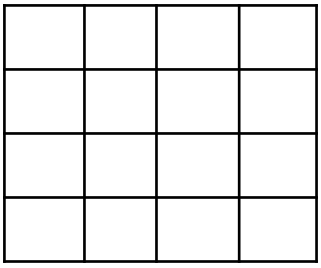

Front

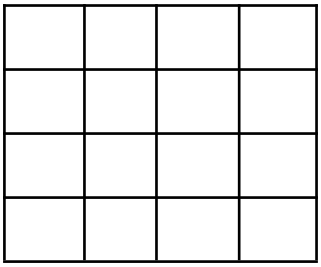

Side

Picture